Pre-Calculus 12

Name:_____
Date:_____

/55

VERTICAL STRETCH AND COMBINED TRANSFORMATIONS OF A QUADRATIC FUNCTION

[5] 1. Given an equation, describe all transformations of the original graph $f(x) = x^2$. Read the transformations left-to-right and list them in order.

Equation	Transformations
$f(x) = 7(x - 10)^2$	
$f(x) = -5(x - 1)^2 + 4$	
$y = 0.5x^2 + 4$	
$f(x) = -3x^2$	
$y - 1 = (x + 2)^2$	

[50] 2. Graph the given function and describe its properties.(10 marks each)

a)

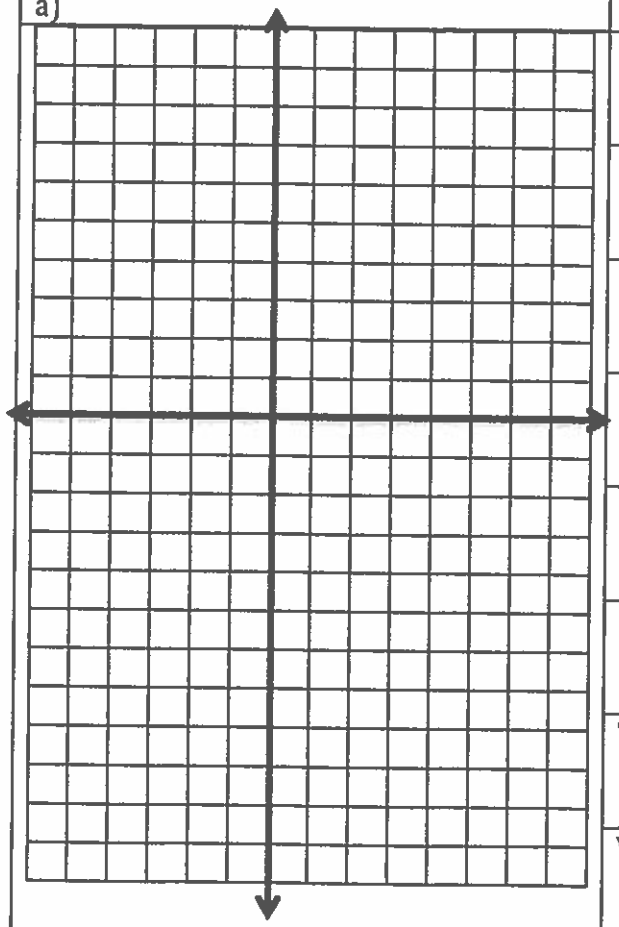

$f(x) = 0.5x^2$	
Coordinates of the vertex	
Opening	
Exact x-intercepts	
Exact y-intercept	
Domain	
Range	
Transformations	
Value of the maximum or minimum	

b)

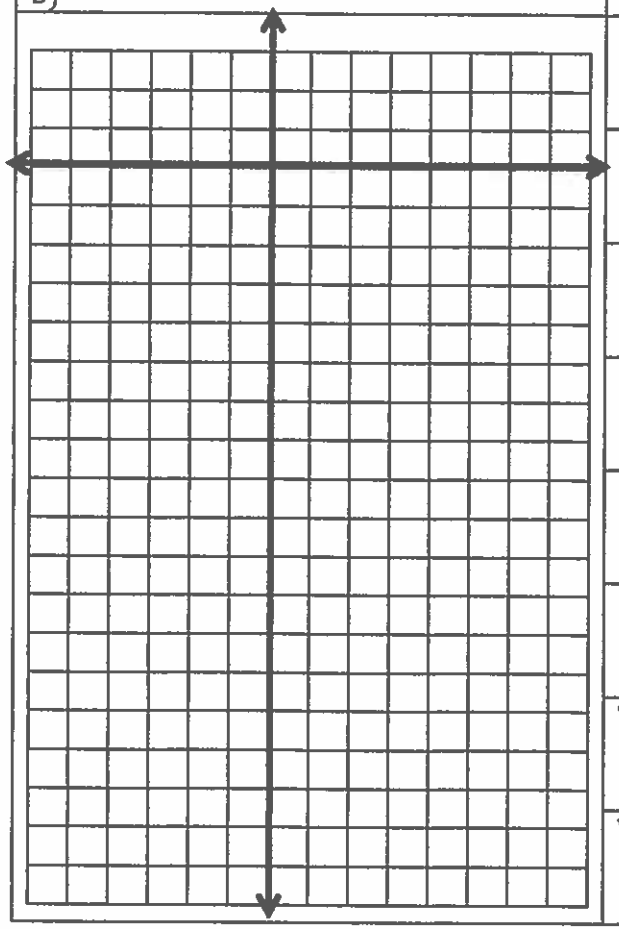

$f(x) = -3x^2$	
Coordinates of the vertex	
Exact x-intercepts	
Opening	
Exact y-intercept	
Domain	
Range	
Transformations	
Value of the maximum or minimum	

c)

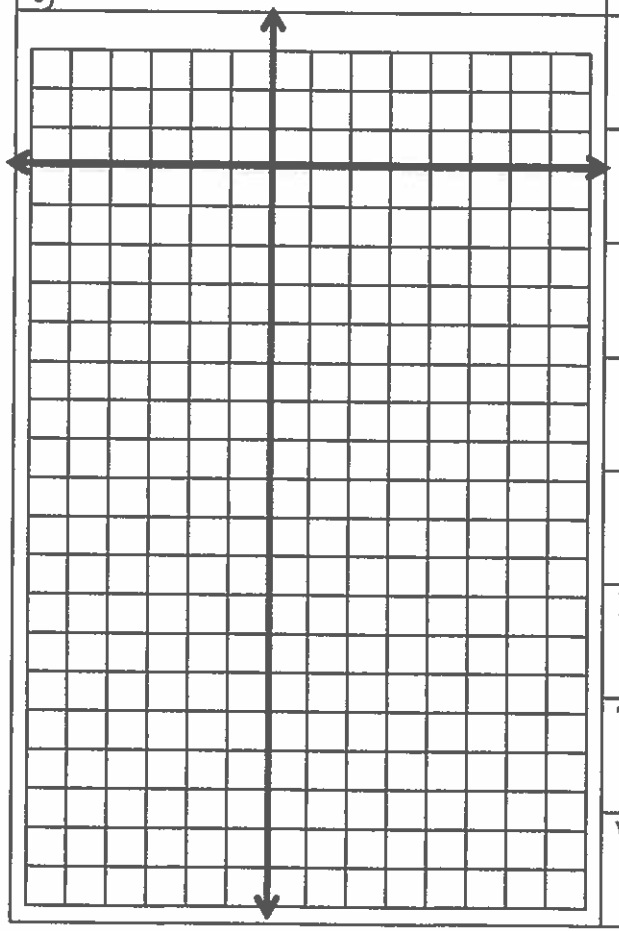

$f(x) = -2x^2 + 1$	
Coordinates of the vertex	
Exact x-intercepts	
Opening	
Exact y-intercept	
Domain	
Range	
Transformations	
Value of the maximum or minimum	

d)

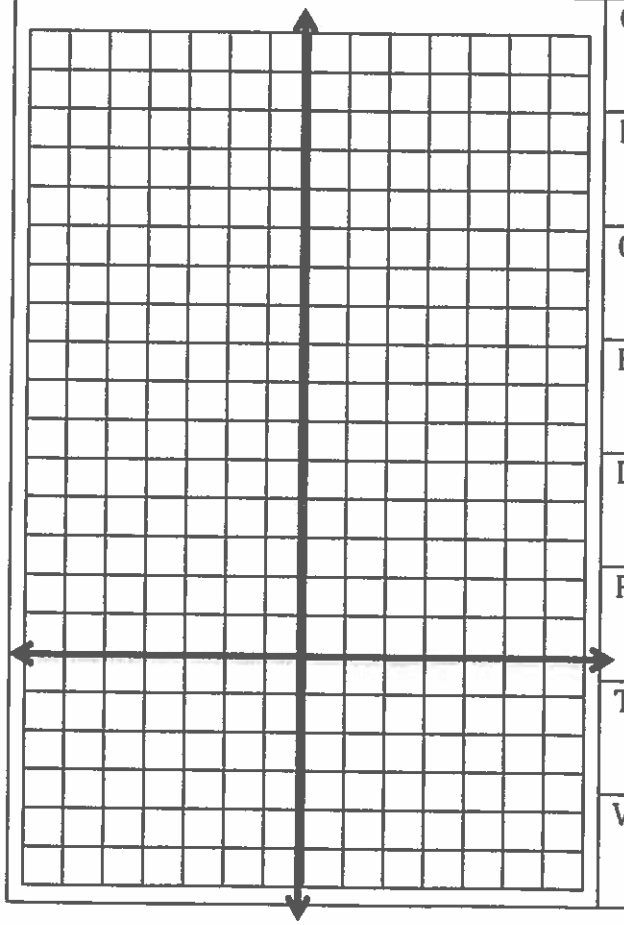

$f(x) = \frac{1}{3}x^2 - 2$	
Coordinates of the vertex	
Exact x-intercepts	
Opening	
Exact y-intercept	
Domain	
Range	
Transformations	
Value of the maximum or minimum	

e)

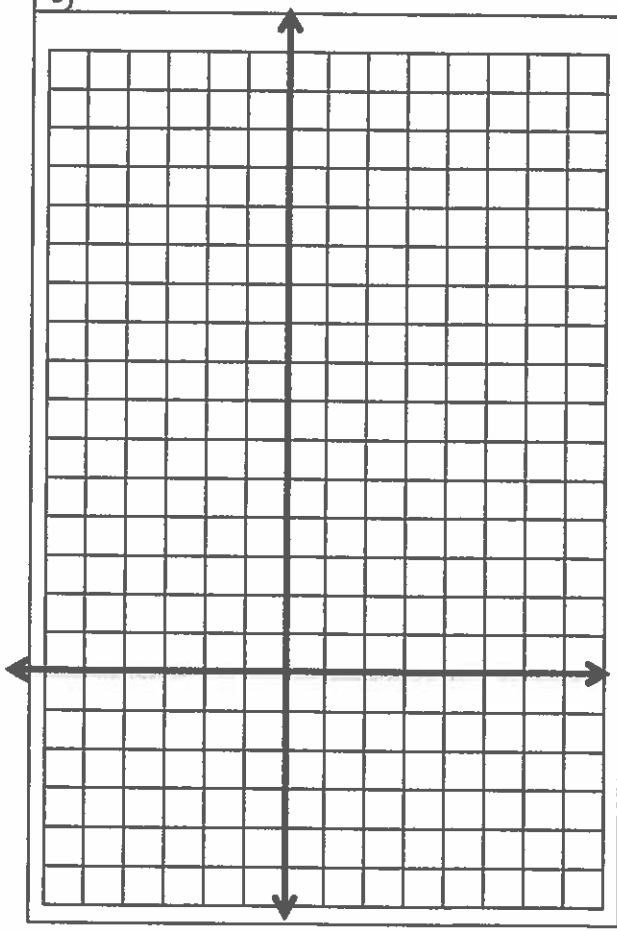

$y = 0.25(x-2)^2 - 4$	
Coordinates of the vertex	
Exact x-intercepts	
Opening	
Exact y-intercept	
Domain	
Range	
Transformations	
Value of the maximum or minimum	

Accept the challenge:

Without using technology and showing all your work, graph and answer the following:

e)

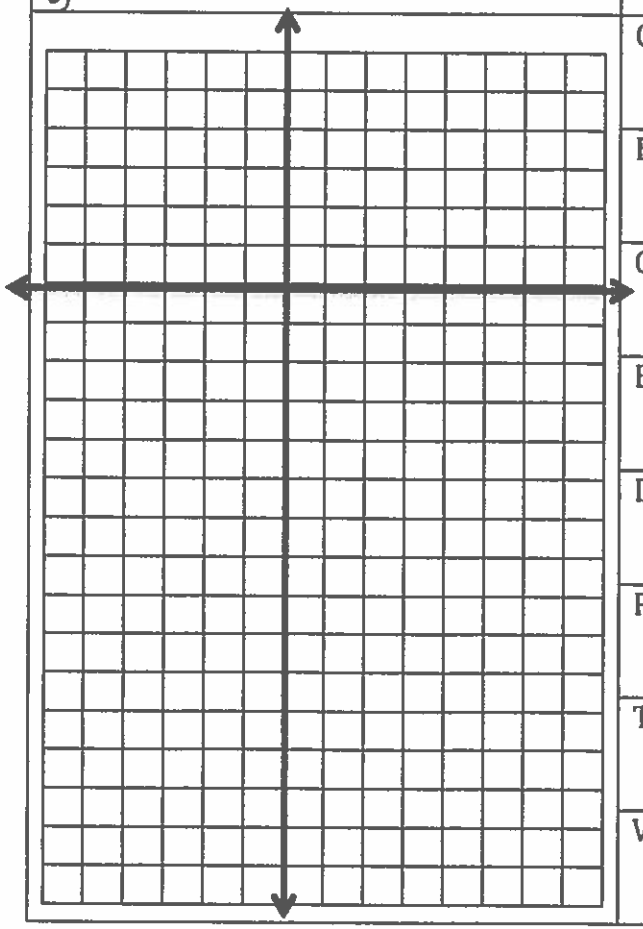

$y = (x+1)(x-6)$	
Coordinates of the vertex	
Exact x-intercepts	
Opening	
Exact y-intercept	
Domain	
Range	
Transformations	
Value of the maximum or minimum	